NAME _____ DATE _____

MORE OR LESS

Draw quick tens and ones to show the number. Then draw 1 more or 10 more.

1)

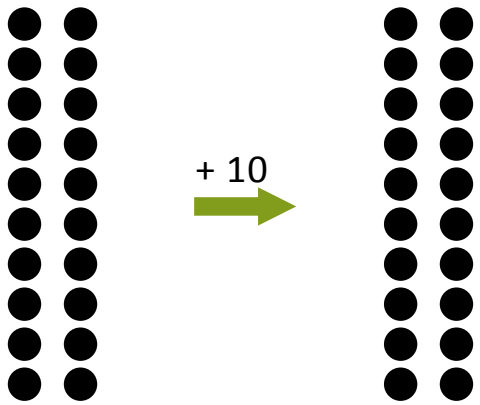

10 more than 20 is ____

2)

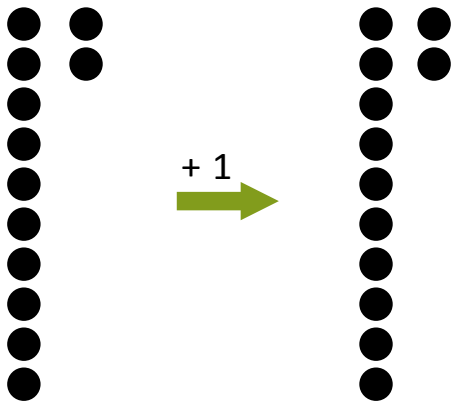

1 more than 12 is ____

3)

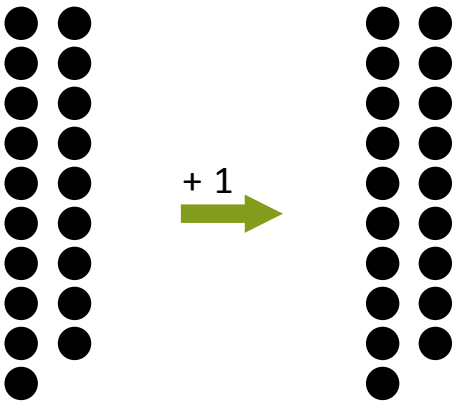

1 more than 19 is ____

4)

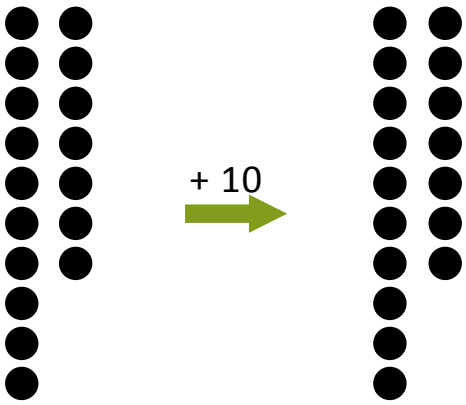

10 more than 17 is ____

5)

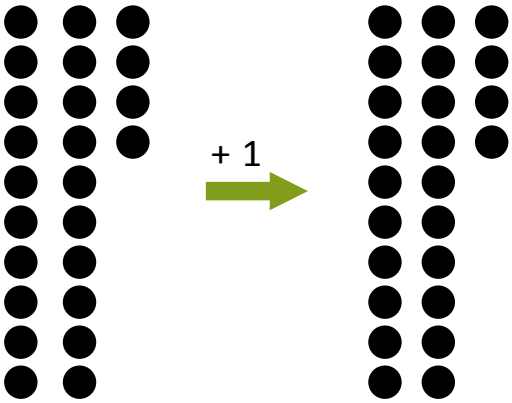

1 more than 24 is ____

6)

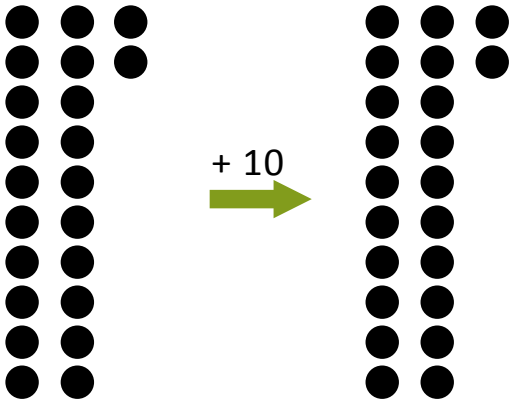

10 more than 22 is ____

edubuzzkids.com © 2013. All Rights Reserved.